# AP® Statistics
# 2005 Sample Student Responses
# Form B

## The College Board: Connecting Students to College Success

The College Board is a not-for-profit membership association whose mission is to connect students to college success and opportunity. Founded in 1900, the association is composed of more than 4,700 schools, colleges, universities, and other educational organizations. Each year, the College Board serves over three and a half million students and their parents, 23,000 high schools, and 3,500 colleges through major programs and services in college admissions, guidance, assessment, financial aid, enrollment, and teaching and learning. Among its best-known programs are the SAT®, the PSAT/NMSQT®, and the Advanced Placement Program® (AP®). The College Board is committed to the principles of excellence and equity, and that commitment is embodied in all of its programs, services, activities, and concerns.

Copyright © 2005 by College Board. All rights reserved. College Board, AP Central, APCD, Advanced Placement Program, AP, AP Vertical Teams, Pre-AP, SAT, and the acorn logo are registered trademarks of the College Entrance Examination Board. Admitted Class Evaluation Service, CollegeEd, Connect to college success, MyRoad, SAT Professional Development, SAT Readiness Program, and Setting the Cornerstones are trademarks owned by the College Entrance Examination Board. PSAT/NMSQT is a registered trademark of the College Entrance Examination Board and National Merit Scholarship Corporation. Other products and services may be trademarks of their respective owners. Permission to use copyrighted College Board materials may be requested online at: http://www.collegeboard.com/inquiry/cbpermit.html.

**Visit the College Board on the Web: www.collegeboard.com.**
**AP Central is the official online home for the AP Program and Pre-AP: apcentral.collegeboard.com.**

1A

# STATISTICS
## SECTION II
## Part A
## Questions 1-5

**Spend about 65 minutes on this part of the exam.**

**Percent of Section II grade—75**

**Directions:** Show all your work. Indicate clearly the methods you use, because you will be graded on the correctness of your methods as well as on the accuracy of your results and explanation.

1. The graph below displays the scores of 32 students on a recent exam. Scores on this exam ranged from 64 to 95 points.

```
6 | * *
6 | * *
7 | * * *
7 | * * * *
8 | * * * *
8 | * * * * * *
9 | * * * * * * *
9 | * * * *
```

(a)

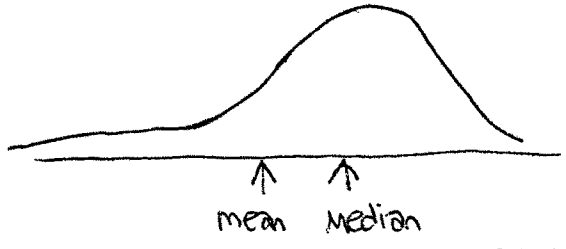

Describe the shape of this distribution.

The distribution is spread from 64-95.
It is slightly skewed to the left.
The median is between 85 and 89.
The IQR goes from around 75-79 up to 90-94

(b) In order to motivate her students, the instructor of the class wants to report that, overall, the class's performance on the exam was high. Which summary statistic, the mean or the median, should the instructor use to report that overall exam performance was high? Explain.

The median score; because the distribution is skewed to the left, the mean is pulled toward the long tail, and thus the median will be higher than the mean

**GO ON TO THE NEXT PAGE.**



Copyright © 2005 by College Board. All rights reserved.
Visit apcentral.collegeboard.com (for AP professionals) and www.collegeboard.com/apstudents (for students and parents).

1A

(c) The midrange is defined as $\frac{\text{maximum} + \text{minimum}}{2}$. Compute this value using the data on the preceding page.

$$\frac{\overset{\text{min}}{64} + \overset{\text{max}}{95}}{2} = 79.5$$

Is the midrange considered a measure of center or a measure of spread? Explain.

A measure of center, because you cannot tell anything about how spread out the data is by this one number; it only gives the value halfway between the highest and lowest values.

GO ON TO THE NEXT PAGE.



Copyright © 2005 by College Board. All rights reserved.
Visit apcentral.collegeboard.com (for AP professionals) and www.collegeboard.com/apstudents (for students and parents).

1B

# STATISTICS
## SECTION II
## Part A
## Questions 1-5

**Spend about 65 minutes on this part of the exam.**

**Percent of Section II grade—75**

**Directions:** Show all your work. Indicate clearly the methods you use, because you will be graded on the correctness of your methods as well as on the accuracy of your results and explanation.

1. The graph below displays the scores of 32 students on a recent exam. Scores on this exam ranged from 64 to 95 points.

```
6 | * *
6 | * *
7 | * * *
7 | * * * *
8 | * * * *
8 | * * * * * *
9 | * * * * * * *
9 | * * * *
```

(a) Describe the shape of this distribution.

The distribution is skewed to the left.

(b) In order to motivate her students, the instructor of the class wants to report that, overall, the class's performance on the exam was high. Which summary statistic, the mean or the median, should the instructor use to report that overall exam performance was high? Explain.

The median because this is the higher value since the distribution is skewed to the left, the few low values effects the mean. This pulls the mean down, causing the median to be greater than the mean in this situation.

**GO ON TO THE NEXT PAGE.**



Copyright © 2005 by College Board. All rights reserved.
Visit apcentral.collegeboard.com (for AP professionals) and www.collegeboard.com/apstudents (for students and parents).

(c) The midrange is defined as $\frac{\text{maximum} + \text{minimum}}{2}$. Compute this value using the data on the preceding page.

$$\frac{64 + 95}{2} = 79.5$$

Is the midrange considered a measure of center or a measure of spread? Explain.

In this case, the midrange is a measure of spread due to the skewness. If the distribution was symmetric, the midrange would be a measure of center because it would equal the value of the mean.

GO ON TO THE NEXT PAGE.



Copyright © 2005 by College Board. All rights reserved.
Visit apcentral.collegeboard.com (for AP professionals) and www.collegeboard.com/apstudents (for students and parents).

1C

# STATISTICS
## SECTION II
## Part A
## Questions 1-5

**Spend about 65 minutes on this part of the exam.**

**Percent of Section II grade—75**

**Directions:** Show all your work. Indicate clearly the methods you use, because you will be graded on the correctness of your methods as well as on the accuracy of your results and explanation.

1. The graph below displays the scores of 32 students on a recent exam. Scores on this exam ranged from 64 to 95 points.

```
6 | * *
6 | * *
7 | * * *
7 | * * * *
8 | * * * *
8 | * * * * * *
9 | * * * * * * *
9 | * * * *
```

(a) Describe the shape of this distribution.

This distribution is skewed to the low marks.
Mode is the nineties-points, meaning that this ninety-something point is the one the largest proportion of the students scores.

(b) In order to motivate her students, the instructor of the class wants to report that, overall, the class's performance on the exam was high. Which summary statistic, the mean or the median, should the instructor use to report that overall exam performance was high? Explain.

The instructor should use the mean to report the high performance. Since the distribution is skewed to the lower scores, if she uses the median, it will be lower than the value of the mean. Since many people (about the half of the students) scored the high points, the mean will be higher than the median, and reporting the mean will be appropriate to report the overall, high performance

**GO ON TO THE NEXT PAGE.**



Copyright © 2005 by College Board. All rights reserved.
Visit apcentral.collegeboard.com (for AP professionals) and www.collegeboard.com/apstudents (for students and parents).

(c) The midrange is defined as $\frac{\text{maximum} + \text{minimum}}{2}$. Compute this value using the data on the preceding page.

minimum = 64
maximum = 95

$$\frac{95 + 64}{2} = 79.5$$

Ans.) 79.5

Is the midrange considered a measure of center or a measure of spread? Explain.

The midrange is considered a measure of spread.
Since the minimum and the maximum values have been taken to compute it, the midrange is a measure of the entire spr

GO ON TO THE NEXT PAGE.



Copyright © 2005 by College Board. All rights reserved.
Visit apcentral.collegeboard.com (for AP professionals) and www.collegeboard.com/apstudents (for students and parents).

2. For an upcoming concert, each customer may purchase up to 3 child tickets and 3 adult tickets. Let $C$ be the number of child tickets purchased by a single customer. The probability distribution of the number of child tickets purchased by a single customer is given in the table below.

| $c$ | 0 | 1 | 2 | 3 |
|---|---|---|---|---|
| $p(c)$ | 0.4 | 0.3 | 0.2 | 0.1 |

(a) Compute the mean and the standard deviation of $C$.

$$\text{mean} = \Sigma(p \cdot c) = (0 \times 0.4) + (1 \times 0.3) + (2 \times 0.2) + (3 \times 0.1)$$

$$= 0 + 0.3 + 0.4 + 0.3 = 1.$$

$$\text{variance} = (0-1)^2 \times 0.4 + (1-1)^2 \times 0.3 + (2-1)^2 \times 0.2 + (3-1)^2 \times 0.1$$

$$= 0.4 + 0 + 0.2 + 0.4 = 1.$$

$$\text{Standard deviation} = \sqrt{\text{variance}} = \sqrt{1} = 1.$$

$E(x)$ $\therefore$ mean $= 1$ ticket

$\sigma$ standard deviation $= 1$

(b) Suppose the mean and the standard deviation for the number of adult tickets purchased by a single customer are 2 and 1.2, respectively. Assume that the numbers of child tickets and adult tickets purchased are independent random variables. Compute the mean and the standard deviation of the total number of adult and child tickets purchased by a single customer.

Total mean = child mean + adult mean

$= 1 + 2 = 3$

Total variance = child variance + adult variance

$= 1 + (1.2)^2 = 2.44$

Standard deviation $= \sqrt{2.44} \approx 1.562$

adult variance
$\parallel$
$(\text{adult standard deviation})^2$

$\therefore$ Total ticket by single customer

mean $= 3$ tickets

standard deviation $= 1.562$

**GO ON TO THE NEXT PAGE.**



Copyright © 2005 by College Board. All rights reserved.
Visit apcentral.collegeboard.com (for AP professionals) and www.collegeboard.com/apstudents (for students and parents).

(c) Suppose each child ticket costs \$15 and each adult ticket costs \$25. Compute the mean and the standard deviation of the total amount spent per purchase.

Number of child tickets

mean = 1 standard deviation = 1

Each ticket costs \$15, so multiplying each value by 15 would cause mean and standard deviation to be multiplied by 15

↳ Price of child tickets [ mean = \$15
standard deviation = $\sigma$ = \$15

---

Number of adult tickets

mean = 2 standard deviation = 1.2

Each ticket costs \$25, so following similar reasoning as above, multiply mean & $\sigma$ by 25.

↳ price of adult tickets [ mean = \$50
$\sigma$ = \$30

---

Total Mean price = mean child price + mean adult price

= \$15 + \$50 = \$65

Total standard deviation = $\sqrt{\sigma_{\text{child price}}^2 + \sigma_{\text{adult price}}^2}$

$= \sqrt{15^2 + 30^2} = 33.541$

∴ Total price $\boxed{\text{Mean} = \$65 \quad \text{Standard deviation} = \$33.541}$

GO ON TO THE NEXT PAGE.



Copyright © 2005 by College Board. All rights reserved.
Visit apcentral.collegeboard.com (for AP professionals) and www.collegeboard.com/apstudents (for students and parents).

2B

2. For an upcoming concert, each customer may purchase up to 3 child tickets and 3 adult tickets. Let $C$ be the number of child tickets purchased by a single customer. The probability distribution of the number of child tickets purchased by a single customer is given in the table below.

| $c$ | 0 | 1 | 2 | 3 |
|---|---|---|---|---|
| $p(c)$ | 0.4 | 0.3 | 0.2 | 0.1 |

(a) Compute the mean and the standard deviation of $C$.

C = # of child tickets purchased by a single customer.

$\mu_C = \sum x_i p_i$

$= (0 \cdot .4) + (1 \cdot .3) + (2 \cdot .2) + (3 \cdot .1)$

$\mu_C = 1$

$\sigma_C^2 = \sum (x_i - \mu_x)^2 p_i$

$= (0-1)^2 .4 + (1-1)^2 .3 + (2-1)^2 .2 + (3-1)^2 .1$

$= .4 + 0 + .2 + .4$

$\sigma_C^2 = 1$

$\sigma = \sqrt{1} = 1.$

(b) Suppose the mean and the standard deviation for the number of adult tickets purchased by a single customer are 2 and 1.2, respectively. Assume that the numbers of child tickets and adult tickets purchased are independent random variables. Compute the mean and the standard deviation of the total number of adult and child tickets purchased by a single customer.

$\mu_{C+A} = \mu_C + \mu_A$

$\mu_{C+A} = 1 + 2 = 3$

$\sigma^2_{C+A} = \sigma^2_C + \sigma^2_A$

$\sigma^2_{C+A} = 1 + 1.44 = 2.44.$

$\sigma_{C+A} = \sqrt{2.44} = 1.56$

GO ON TO THE NEXT PAGE.



Copyright © 2005 by College Board. All rights reserved.
Visit apcentral.collegeboard.com (for AP professionals) and www.collegeboard.com/apstudents (for students and parents).

(c) Suppose each child ticket costs $15 and each adult ticket costs $25. Compute the mean and the standard deviation of the total amount spent per purchase.

Mean # child tickets = 1
Mean # of adult tickets = 2

$15 + 2(25) = 65$

mean amount spent per perchase = 65 $

$\sigma^2$ of child tickets = 1
$\sigma^2$ of adult tickets = 1.44

$15 + 1.44(25) = 51$

$\sqrt{51} = 7.14$

standard deviation of total amount spent per purchase = 7.14 $

GO ON TO THE NEXT PAGE.



Copyright © 2005 by College Board. All rights reserved.
Visit apcentral.collegeboard.com (for AP professionals) and www.collegeboard.com/apstudents (for students and parents).

2C

2. For an upcoming concert, each customer may purchase up to 3 child tickets and 3 adult tickets. Let $C$ be the number of child tickets purchased by a single customer. The probability distribution of the number of child tickets purchased by a single customer is given in the table below.

| $c$ | 0 | 1 | 2 | 3 |
|---|---|---|---|---|
| $p(c)$ | 0.4 | 0.3 | 0.2 | 0.1 |

(a) Compute the mean and the standard deviation of $C$.

mean: $(0 \cdot .4) + (1 \cdot .3) + (2 \cdot .2) + (3 \cdot .1) = 1$

Standard deviation:

$$\sqrt{\frac{(.3)(.7)}{1} + \frac{(.2)(.8)}{2} + \frac{(.1)(.9)}{3}} = .565685\ldots \approx .566$$

(b) Suppose the mean and the standard deviation for the number of adult tickets purchased by a single customer are 2 and 1.2, respectively. Assume that the numbers of child tickets and adult tickets purchased are independent random variables. Compute the mean and the standard deviation of the total number of adult and child tickets purchased by a single customer.

mean: $\frac{2+1}{2} = 1.5$

Stan. dev: $\sqrt{\frac{1.2^2}{2} + \frac{.566^2}{1}} = 1.019978\ldots \approx 1.02$

GO ON TO THE NEXT PAGE.



Copyright © 2005 by College Board. All rights reserved.
Visit apcentral.collegeboard.com (for AP professionals) and www.collegeboard.com/apstudents (for students and parents).

2C

(c) Suppose each child ticket costs \$15 and each adult ticket costs \$25. Compute the mean and the standard deviation of the total amount spent per purchase.

$(1 \cdot 15) + (2 \cdot 25) = \$65$

$(.566 \cdot 15) + (1.2 \cdot 25) = \$38.49$

GO ON TO THE NEXT PAGE.



Copyright © 2005 by College Board. All rights reserved.
Visit apcentral.collegeboard.com (for AP professionals) and www.collegeboard.com/apstudents (for students and parents).

3. In search of a mosquito repellent that is safer than the ones that are currently on the market, scientists have developed a new compound that is rated as less toxic than the current compound, thus making a repellent that contains this new compound safer for human use. Scientists also believe that a repellent containing the new compound will be more effective than the ones that contain the current compound. To test the effectiveness of the new compound versus that of the current compound, scientists have randomly selected 100 people from a state.

Up to 100 bins, with an equal number of mosquitoes in each bin, are available for use in the study. After a compound is applied to a participant's forearm, the participant will insert his or her forearm into a bin for 1 minute, and the number of mosquito bites on the arm at the end of that time will be determined.

(a) Suppose this study is to be conducted using a completely randomized design. Describe a randomization process and identify an inference procedure for the study.

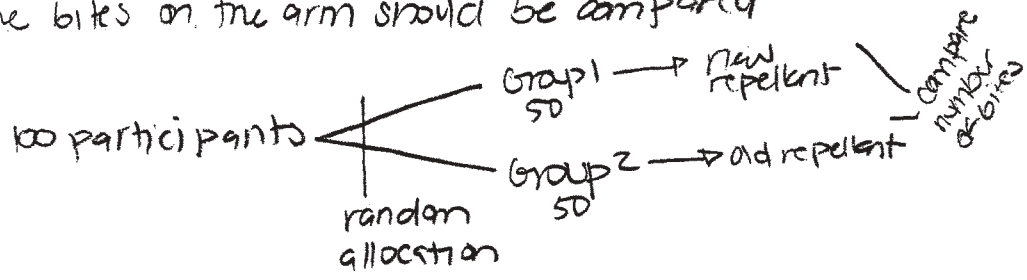

First, you should obtain an alphabetical list of the names of the randomly selected participants. Then number them from 001 to 100 corresponding to the random digit table. Using the table or a calculator, randomly select the first 50 numbers. These participants will be in group 1 and recieve the new repellent. The remaining 50 participants will be in group 2 and recieve the old repellent. Each participant will place their arm in a seperate bin and after 1 minute the bites on the arm should be compared for both groups.

• The best inference procedure for this study would be a two sample t-test, because you have two independent samples and can compare the mean number of bites for group 1 and group 2.

$H_0: \mu_1 = \mu_2$

$H_a: \mu_1 < \mu_2$

$\mu_1$ = population mean number of bites for new repellent.

$\mu_2$ = population mean number of bites for old repellent.

GO ON TO THE NEXT PAGE.



Copyright © 2005 by College Board. All rights reserved.
Visit apcentral.collegeboard.com (for AP professionals) and www.collegeboard.com/apstudents (for students and parents).

(b) Suppose this study is to be conducted using a matched-pairs design. Describe a randomization process and identify an inference procedure for the study.

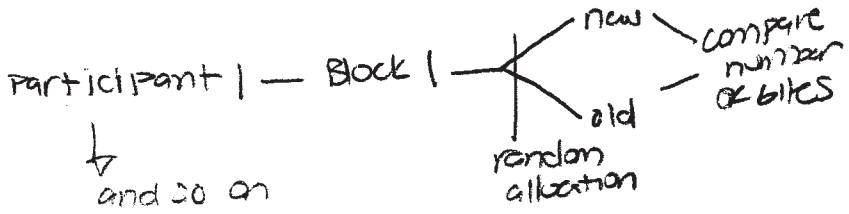

For a matched pairs design, each subject could test both repellents. To decide which repellent they will test first, you can toss a coin for each participant. If it comes up heads they can use the new repellent first and the old one second and vice versa for tails. Then have each subject test both repellents in the same bin of misquitoes and compare the number of bites for each participant.

- The best test for this study would be a matched pairs t test. You can subtract the amount of bites with the old repellent the number with the new repellent and calculate the mean difference.

$\mu$: population mean amount of

$H_0: \mu = 0$

$H_0: \mu < 0$

(c) Which of the designs, the one in part (a) or the one in part (b), is better for testing the effectiveness of the new compound versus that of the current compound? Justify your answer.

The design in part (b) would probably be the best because having each subject try each repellent would prevent the confounding of variables, like whether misquitoes just tend to bite that person more and whether or not the new repellent is more effective, or whether the misquitoes in that particular bin reacted differently.

GO ON TO THE NEXT PAGE.



Copyright © 2005 by College Board. All rights reserved.
Visit apcentral.collegeboard.com (for AP professionals) and www.collegeboard.com/apstudents (for students and parents).

3. In search of a mosquito repellent that is safer than the ones that are currently on the market, scientists have developed a new compound that is rated as less toxic than the current compound, thus making a repellent that contains this new compound safer for human use. Scientists also believe that a repellent containing the new compound will be more effective than the ones that contain the current compound. To test the effectiveness of the new compound versus that of the current compound, scientists have randomly selected 100 people from a state.

Up to 100 bins, with an equal number of mosquitoes in each bin, are available for use in the study. After a compound is applied to a participant's forearm, the participant will insert his or her forearm into a bin for 1 minute, and the number of mosquito bites on the arm at the end of that time will be determined.

(a) Suppose this study is to be conducted using a completely randomized design. Describe a randomization process and identify an inference procedure for the study.

First, number everyone from 00 to 99. Choose a row number from the random table by randomization. Go through the numbers by 2 digits. The first 50 numbers from that row between 00 and 99 will be chosen. People with the corresponding numbers will be selected to test the new compound. If the same number appears before the 50th number, disregard that number and choose the next one. After getting the 50 people, other 50 people will test the current compound.

After counting the number of mosquito bites, find if the $mean_{(1)}$ of mosquito bites from the people who were tested with the new compound is less than the $mean_{(2)}$ of those who were tested with the current compound. Using the 2 sample T Test, if the $mean_{(1)}$ is significantly lower than the $mean_{(2)}$, then the new compound is effective. If not, there is no significant evidence that the new compond is better.

GO ON TO THE NEXT PAGE.



Copyright © 2005 by College Board. All rights reserved.
Visit apcentral.collegeboard.com (for AP professionals) and www.collegeboard.com/apstudents (for students and parents).

(b) Suppose this study is to be conducted using a matched-pairs design. Describe a randomization process and identify an inference procedure for the study.

Repeat the procedure from (a) until we pick the first 50 people. These people will test the new compound with their right arm and the current compound with the left arm. The other 50 people will test the new compound with their left arm and the current compound with the right arm.

Each person will find the difference of mosquito bites on their arms. (Mosquito bites using the new compound − mosquito bites using the current compound). Find the mean and standard deviation of these differences. Then test this mean against $H_0: \mu_{(mean)} = 0$. If the mean of the differences are significantly smaller than 0, the new compound is effective. If not, there is no evidence that the two compounds are different

(c) Which of the designs, the one in part (a) or the one in part (b), is better for testing the effectiveness of the new compound versus that of the current compound? Justify your answer.

A Matched-Pair Design (part B) is better since the two compounds are tested on the same person, who has the same traits. If we just test separately (part A), the two group may have certain traits that will favor one compound over the other, or one group or 50 people may have many people who don't get mosquito bites easily. Therefore, to find if there is a difference, procedure in part (B) is better.

GO ON TO THE NEXT PAGE.



Copyright © 2005 by College Board. All rights reserved.
Visit apcentral.collegeboard.com (for AP professionals) and www.collegeboard.com/apstudents (for students and parents).

3.

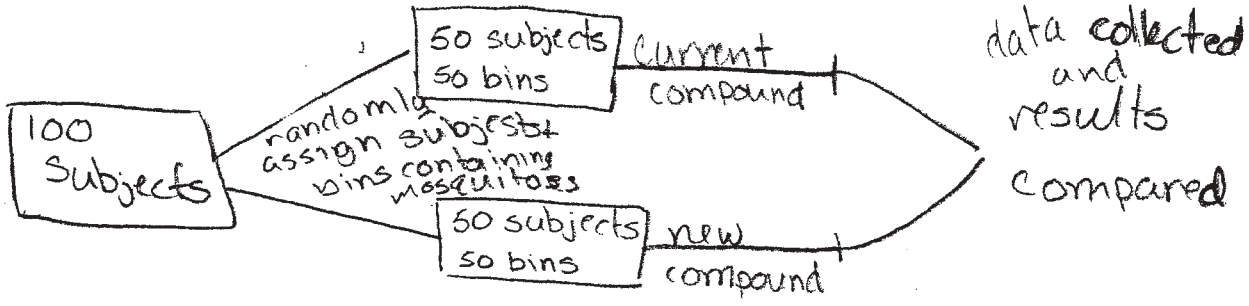

In search of a mosquito repellent that is safer than the ones that are currently on the market, scientists have developed a new compound that is rated as less toxic than the current compound, thus making a repellent that contains this new compound safer for human use. Scientists also believe that a repellent containing the new compound will be more effective than the ones that contain the current compound. To test the effectiveness of the new compound versus that of the current compound, scientists have randomly selected 100 people from a state.

Up to 100 bins, with an equal number of mosquitoes in each bin, are available for use in the study. After a compound is applied to a participant's forearm, the participant will insert his or her forearm into a bin for 1 minute, and the number of mosquito bites on the arm at the end of that time will be determined.

(a) Suppose this study is to be conducted using a completely randomized design. Describe a randomization process and identify an inference procedure for the study.

The scientists should randomly assign the 100 subjects to one of two groups. Group A will have 50 subjects and group B will have 50 subjects. The scientists should then randomly assign 50 of the bins containing mosquitos to group A and 50 of the bins to group B. The subjects in group A would apply the current compound to their arm and will place it in the randomly assigned bin for 1 minute. The subjects in group B will do the same only will use the new compound. Once the data has been collected, the results will be compared

GO ON TO THE NEXT PAGE.



Copyright © 2005 by College Board. All rights reserved.
Visit apcentral.collegeboard.com (for AP professionals) and www.collegeboard.com/apstudents (for students and parents).

(b) Suppose this study is to be conducted using a matched-pairs design. Describe a randomization process and identify an inference procedure for the study.

Each subject will be randomly assigned a bin containing mosquitoes. On their right arm the subjects will put the current compound while on the other they will put the new compound. They will insert each arm into the bin for 1 minute. At the end of 1 minute the number of mosquito bites will be counted and the results will be compared.

(c) Which of the designs, the one in part (a) or the one in part (b), is better for testing the effectiveness of the new compound versus that of the current compound? Justify your answer.

The design in part(b) is better for testing the effectiveness of the new compound versus that of the current compound because 1 bin of mosquitoes may have a tendancy to bite more than another. Also, some people may be more suseptable to mosquito bites than others.

GO ON TO THE NEXT PAGE.



Copyright © 2005 by College Board. All rights reserved.
Visit apcentral.collegeboard.com (for AP professionals) and www.collegeboard.com/apstudents (for students and parents).

4. A researcher believes that treating seeds with certain additives before planting can enhance the growth of plants. An experiment to investigate this is conducted in a greenhouse. From a large number of Roma tomato seeds, 24 seeds are randomly chosen and 2 are assigned to each of 12 containers. One of the 2 seeds is randomly selected and treated with the additive. The other seed serves as a control. Both seeds are then planted in the same container. The growth, in centimeters, of each of the 24 plants is measured after 30 days. These data were used to generate the partial computer output shown below. Graphical displays indicate that the assumption of normality is not unreasonable.

| | N | Mean | StDev | SE Mean |
|---|---|---|---|---|
| Control | 12 | 15.989 | 1.098 | 0.317 |
| Treatment | 12 | 18.004 | 1.175 | 0.339 |
| Difference | 12 | −2.015 | 1.163 | 0.336 |

(a) Construct a confidence interval for the mean difference in growth, in centimeters, of the plants from the untreated and treated seeds. Be sure to interpret this interval.

$CI = \bar{x} \pm t \cdot \frac{s}{\sqrt{n}}$ t at C = 95% and d.f. = 12 − 1 = 11

t = 2.201

$= -2.015 \pm \frac{2.201(1.163)}{\sqrt{12}}$

$= (-2.754, -1.276)$ in cm.

meaning:
We are 95% confident that the interval contains the true mean difference in growth

GO ON TO THE NEXT PAGE.



Copyright © 2005 by College Board. All rights reserved.
Visit apcentral.collegeboard.com (for AP professionals) and www.collegeboard.com/apstudents (for students and parents).

(b) Based only on the confidence interval in part (a), is there sufficient evidence to conclude that there is a significant mean difference in growth of the plants from untreated seeds and the plants from treated seeds? Justify your conclusion.

Yes, based only on the confidence interval in part (a), there is sufficient evidence to conclude that there is a significant mean difference in growth of the plants from untreated seeds and the plants from treated seeds.

If we were to presume there is not a significant mean difference,

$H_0: \mu_d = 0$ , when $\mu_d$ is the mean difference.

$H_a: \mu_d \neq 0$

However $\mu_d = 0$ is not even contained in the 95% interval obtained in (a). Hence, we can, at 95% ~~re~~ confidence, reject the $H_0$ and conclude that there is a significant mean growth.

GO ON TO THE NEXT PAGE.



Copyright © 2005 by College Board. All rights reserved.
Visit apcentral.collegeboard.com (for AP professionals) and www.collegeboard.com/apstudents (for students and parents).

4. A researcher believes that treating seeds with certain additives before planting can enhance the growth of plants. An experiment to investigate this is conducted in a greenhouse. From a large number of Roma tomato seeds, 24 seeds are randomly chosen and 2 are assigned to each of 12 containers. One of the 2 seeds is randomly selected and treated with the additive. The other seed serves as a control. Both seeds are then planted in the same container. The growth, in centimeters, of each of the 24 plants is measured after 30 days. These data were used to generate the partial computer output shown below. Graphical displays indicate that the assumption of normality is not unreasonable.

| | N | Mean | StDev | SE Mean |
|---|---|---|---|---|
| Control | 12 | 15.989 | 1.098 | 0.317 |
| Treatment | 12 | 18.004 | 1.175 | 0.339 |
| Difference | 12 | −2.015 | 1.163 | 0.336 |

(a) Construct a confidence interval for the mean difference in growth, in centimeters, of the plants from the untreated and treated seeds. Be sure to interpret this interval.

95% CI → t

① Requirements →

1. Assume normal population of growth
2. Sample is randomly chosen
3. s is known.

CI = statistic ± critical value (standard deviation)

$= -2.015 \pm 2.069 \left( \frac{1.163}{\sqrt{24}} \right)$

df = 23.

$= 2.015 \pm 2.069 (0.24)$

$= 2.015 \pm 0.491$

$= \boxed{2.506 \text{ to } 1.523}$

I am 95% confident that the mean population difference in growth, in cm, of the plants from the untreated and treated seed is between 2.506 and 1.523, with the control being the one that grows less.

GO ON TO THE NEXT PAGE.



Copyright © 2005 by College Board. All rights reserved.
Visit apcentral.collegeboard.com (for AP professionals) and www.collegeboard.com/apstudents (for students and parents).

(b) Based only on the confidence interval in part (a), is there sufficient evidence to conclude that there is a significant mean difference in growth of the plants from untreated seeds and the plants from treated seeds? Justify your conclusion.

$H_0: \mu_d = 0$, where $\mu_d$ is the mean diff in growth of plants from untreated and treated seeds.

$H_a: \mu_d \neq 0$

Because 0 is not contained in the 95% CI interval for mean different [2.506, 1.523] it is reasonable to reject the $H_0$. So, there is sufficient evidence to conclude that there is a significant mean difference, since the difference is not 0.

GO ON TO THE NEXT PAGE.



Copyright © 2005 by College Board. All rights reserved.
Visit apcentral.collegeboard.com (for AP professionals) and www.collegeboard.com/apstudents (for students and parents).

4C

4. A researcher believes that treating seeds with certain additives before planting can enhance the growth of plants. An experiment to investigate this is conducted in a greenhouse. From a large number of Roma tomato seeds, 24 seeds are randomly chosen and 2 are assigned to each of 12 containers. One of the 2 seeds is randomly selected and treated with the additive. The other seed serves as a control. Both seeds are then planted in the same container. The growth, in centimeters, of each of the 24 plants is measured after 30 days. These data were used to generate the partial computer output shown below. Graphical displays indicate that the assumption of normality is not unreasonable.

| | N | Mean | StDev | SE Mean |
|---|---|---|---|---|
| Control | 12 | 15.989 | 1.098 | 0.317 |
| Treatment | 12 | 18.004 | 1.175 | 0.339 |
| Difference | 12 | −2.015 | 1.163 | 0.336 |

(a) Construct a confidence interval for the mean difference in growth, in centimeters, of the plants from the untreated and treated seeds. Be sure to interpret this interval.

conditions: random (stated in problem)
$\sigma$ unknown (t-test)
~~indep~~ normal (stated, implied)
~~matched~~ paired (implied)

$\bar{x}_d \pm t^* \frac{s_d}{\sqrt{n}}$ 95% → $t^* = 1.96$

~~$t^* = 1.96$~~

$-2.015 \pm 1.96\left(\frac{1.163}{\sqrt{12}}\right)$

$(-2.67, -1.36)$

There's 95% confidence that true mean difference is between the values of −2.67 and −1.36.

GO ON TO THE NEXT PAGE.



Copyright © 2005 by College Board. All rights reserved.
Visit apcentral.collegeboard.com (for AP professionals) and www.collegeboard.com/apstudents (for students and parents).

4C

(b) Based only on the confidence interval in part (a), is there sufficient evidence to conclude that there is a significant mean difference in growth of the plants from untreated seeds and the plants from treated seeds? Justify your conclusion.

Yes because 0 is not included in the interval.
Hence, there must be a significant mean difference in the growth

GO ON TO THE NEXT PAGE.



Copyright © 2005 by College Board. All rights reserved.
Visit apcentral.collegeboard.com (for AP professionals) and www.collegeboard.com/apstudents (for students and parents).

5.

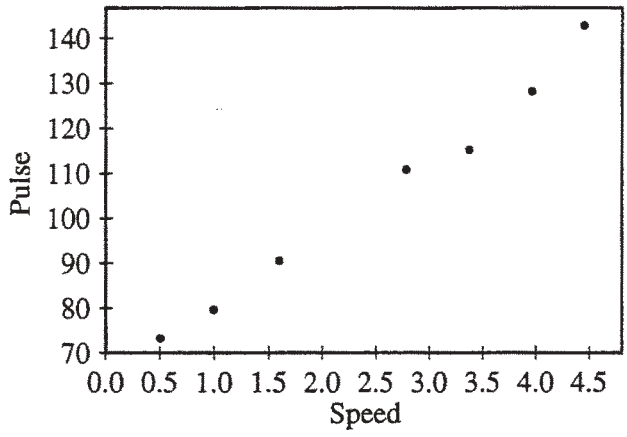

John believes that as he increases his walking speed, his pulse rate will increase. He wants to model this relationship. John records his pulse rate, in beats per minute (bpm), while walking at each of seven different speeds, in miles per hour (mph). A scatterplot and regression output are shown below.

Regression Analysis: Pulse Versus Speed

| Predictor | Coef | SE Coef | T | P |
|---|---|---|---|---|
| Constant | 63.457 | 2.387 | 26.58 | 0.000 |
| Speed | 16.2809 | 0.8192 | 19.88 | 0.000 |

S = 3.087 R-Sq = 98.7% R-Sq (adj) = 98.5%

Analysis of Variance

| Source | DF | SS | MS | F | P |
|---|---|---|---|---|---|
| Regression | 1 | 3763.2 | 3763.2 | 396.13 | 0.000 |
| Residual | 5 | 47.6 | 9.5 | | |
| Total | 6 | 3810.9 | | | |

(a) Using the regression output, write the equation of the fitted regression line.

$\hat{y} = 63.457 + 16.2809x$

$\hat{y}$ = estimated pulse rate (bpm)

$x$ = walking speed (mph)

GO ON TO THE NEXT PAGE.



Copyright © 2005 by College Board. All rights reserved.
Visit apcentral.collegeboard.com (for AP professionals) and www.collegeboard.com/apstudents (for students and parents).

(b) Do your estimates of the slope and intercept parameters have meaningful interpretations in the context of this question? If so, provide interpretations in this context. If not, explain why not.

Yes, they do have meaningful interpretations in the context. The intercept parameter is 63.457 bpm, which is when walking speed = 0. This shows that the resting pulse rate would be expected to be close to 63.457 bpm. The slope parameter is 16.2809, which means that for every increase in the walking speed by the increment of 1mph, the pulse rate is expected to rise by 16.2809 bpm.

(c) John wants to provide a 98 percent confidence interval for the slope parameter in his final report. Compute the margin of error that John should use. Assume that conditions for inference are satisfied.

margin of error = $t \cdot SE$

$SE = .8192$ is given

At 98% Confidence, with degrees of freedom = $7-2=5$,

$t = 3.365$

margin of error = $(3.365)(.8192)$
$= \pm 2.757$

GO ON TO THE NEXT PAGE.



Copyright © 2005 by College Board. All rights reserved.
Visit apcentral.collegeboard.com (for AP professionals) and www.collegeboard.com/apstudents (for students and parents).

5.

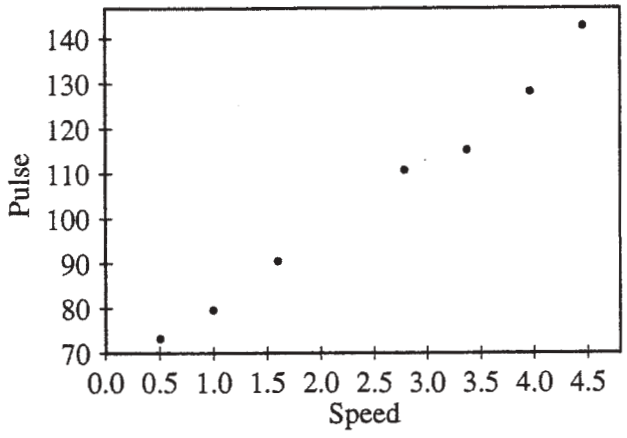

John believes that as he increases his walking speed, his pulse rate will increase. He wants to model this relationship. John records his pulse rate, in beats per minute (bpm), while walking at each of seven different speeds, in miles per hour (mph). A scatterplot and regression output are shown below.

Regression Analysis: Pulse Versus Speed

| Predictor | Coef | SE Coef | T | P |
|---|---|---|---|---|
| Constant | 63.457 | 2.387 | 26.58 | 0.000 |
| Speed | 16.2809 | 0.8192 | 19.88 | 0.000 |

S = 3.087 R-Sq = 98.7% R-Sq (adj) = 98.5%

Analysis of Variance

| Source | DF | SS | MS | F | P |
|---|---|---|---|---|---|
| Regression | 1 | 3763.2 | 3763.2 | 396.13 | 0.000 |
| Residual | 5 | 47.6 | 9.5 | | |
| Total | 6 | 3810.9 | | | |

(a) Using the regression output, write the equation of the fitted regression line.

$\hat{y} = 63.457 + 16.2809x$

GO ON TO THE NEXT PAGE.



Copyright © 2005 by College Board. All rights reserved.
Visit apcentral.collegeboard.com (for AP professionals) and www.collegeboard.com/apstudents (for students and parents).

(b) Do your estimates of the slope and intercept parameters have meaningful interpretations in the context of this question? If so, provide interpretations in this context. If not, explain why not.

The estimates of the slope and intercept parameters are meaningful.

The slope of 16.2809 means that as John's walking speed increases by 1 mile/hour, his heart rate increases on average by 16.2809 beats per minute.

The intercept occurs when John's walking speed is zero. ~~However~~ Thus, the intercept of 63.457 means that John's resting heart rate is around 63.457

(c) John wants to provide a 98 percent confidence interval for the slope parameter in his final report. Compute the margin of error that John should use. Assume that conditions for inference are satisfied.

confidence interval :

$b_1 \pm \boxed{t^* \, SE_{b_1}}$ → margin of error.

$t^* = 3.365$ $df = n-2 = 5$

$SE_{b_1} = 0.8192$

$t^* \, SE_{b_1} = (3.365)(0.8192) = \boxed{2.7566}$

GO ON TO THE NEXT PAGE.



Copyright © 2005 by College Board. All rights reserved.
Visit apcentral.collegeboard.com (for AP professionals) and www.collegeboard.com/apstudents (for students and parents).

5C

5.

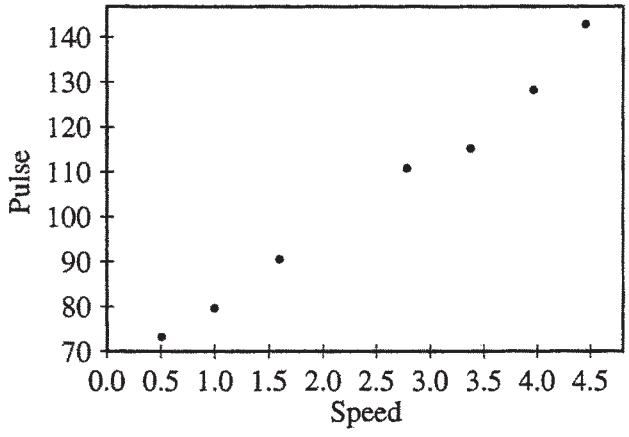

John believes that as he increases his walking speed, his pulse rate will increase. He wants to model this relationship. John records his pulse rate, in beats per minute (bpm), while walking at each of seven different speeds, in miles per hour (mph). A scatterplot and regression output are shown below.

Regression Analysis: Pulse Versus Speed

| Predictor | Coef | SE Coef | T | P |
|---|---|---|---|---|
| Constant | 63.457 | 2.387 | 26.58 | 0.000 |
| Speed | 16.2809 | 0.8192 | 19.88 | 0.000 |

S = 3.087 R-Sq = 98.7% R-Sq (adj) = 98.5%

Analysis of Variance

| Source | DF | SS | MS | F | P |
|---|---|---|---|---|---|
| Regression | 1 | 3763.2 | 3763.2 | 396.13 | 0.000 |
| Residual | 5 | 47.6 | 9.5 | | |
| Total | 6 | 3810.9 | | | |

(a) Using the regression output, write the equation of the fitted regression line.

Predicted Pulse = 63.457 + 16.2809 (Speed)

GO ON TO THE NEXT PAGE.



Copyright © 2005 by College Board. All rights reserved.
Visit apcentral.collegeboard.com (for AP professionals) and www.collegeboard.com/apstudents (for students and parents).

5C

(b) Do your estimates of the slope and intercept parameters have meaningful interpretations in the context of this question? If so, provide interpretations in this context. If not, explain why not.

Yes. The slope parameter tells you how much the pulse rate increases as speed increases. The intercept parameter tells you what the pulse rate is without the speed or while standing still.

(c) John wants to provide a 98 percent confidence interval for the slope parameter in his final report. Compute the margin of error that John should use. Assume that conditions for inference are satisfied.

margin of error $= z^*(SE_b) = 2.326(.8192) = 1.905$

GO ON TO THE NEXT PAGE.



Copyright © 2005 by College Board. All rights reserved.
Visit apcentral.collegeboard.com (for AP professionals) and www.collegeboard.com/apstudents (for students and parents).

6A

## Part B

## Question 6

**Spend about 25 minutes on this part of the exam.**

**Percent of Section II grade—25**

**Directions:** Show all your work. Indicate clearly the methods you use, because you will be graded on the correctness of your methods as well as on the accuracy of your results and explanation.

6. Regulations require that product labels on containers of food that are available for sale to the public accurately state the amount of food in those containers. Specifically, if milk containers are labeled to have 128 fluid ounces and the mean number of fluid ounces of milk in the containers is at least 128, the milk processor is considered to be in compliance with the regulations. The filling machines can be set to the labeled amount. Variability in the filling process causes the actual contents of milk containers to be normally distributed. A random sample of 12 containers of milk was drawn from the milk processing line in a plant, and the amount of milk in each container was recorded.

(a) The sample mean and standard deviation of this sample of 12 containers of milk were 127.2 ounces and 2.1 ounces, respectively. Is there sufficient evidence to conclude that the packaging plant is not in compliance with the regulations? Provide statistical justification for your answer.

$n = 12$ $\quad H_0: \mu \geq 128$

$\bar{x} = 127.2$ $\quad H_a: \mu < 128$

$s = 2.1$

Since population standard deviation is unknown, we use the t-test for single sample mean. Assumptions are met, since the question states that contents are normally distributed and that the sample was a simple random sample.

$$t = \frac{\bar{x} - \mu}{\left(\frac{s}{\sqrt{n}}\right)} = \frac{127.2 - 128}{\left(\frac{2.1}{\sqrt{12}}\right)} = -1.31966$$

Using the graphing calculator, we obtain the p-value of 0.1069.

Since p-value is sufficiently large, we do not have evidence against $H_0$ and conclude that there is not sufficient evidence that the packaging plant is not in compliance with regulations.

GO ON TO THE NEXT PAGE.



Copyright © 2005 by College Board. All rights reserved.
Visit apcentral.collegeboard.com (for AP professionals) and www.collegeboard.com/apstudents (for students and parents).

6A

Inspectors decide to study a particular filling machine within this plant further. For this machine, the amount of milk in the containers has a mean of 128.0 fluid ounces and a standard deviation of 2.0 fluid ounces.

(b) What is the probability that a randomly selected container filled by this machine contains at least 125 fluid ounces?

$$z = \frac{125 - 128}{2} = -1.5$$

$$P(z \geq -1.5) = \boxed{.933}$$

(c) An inspector will randomly select 12 containers filled by this machine and record the amount of milk in each. What is the probability that the minimum (smallest amount of milk) recorded in the 12 containers will be at least 125 fluid ounces? (Note: In order for the minimum to be at least 125 fluid ounces, each of the 12 containers must contain at least 125 fluid ounces.)

Let X be a random variable following binomial distribution with $p = .933$, $n = 12$

$$P(X = 12) = \binom{12}{12}(.933)^{12}(1 - .933)^{0}$$

$$= (.933)^{12} = \boxed{.435}$$

An analyst wants to use simulation to investigate the sampling distribution of the minimum. This analyst randomly generates 150 samples, each consisting of 12 observations, from a normal distribution with mean 128 and standard deviation 2 and finds the minimum for each sample. The 150 minimums (sorted from smallest to largest) are shown on the next page.

**GO ON TO THE NEXT PAGE.**



Copyright © 2005 by College Board. All rights reserved.
Visit apcentral.collegeboard.com (for AP professionals) and www.collegeboard.com/apstudents (for students and parents).

6A

| Sample | Minimum | Sample | Minimum | Sample | Minimum |
|---|---|---|---|---|---|
| 1 | 121.45 | 51 | 124.28 | 101 | 125.25 |
| 2 | 122.51 | 52 | 124.29 | 102 | 125.31 |
| 3 | 122.53 | 53 | 124.30 | 103 | 125.36 |
| 4 | 122.72 | 54 | 124.31 | 104 | 125.38 |
| 5 | 122.75 | 55 | 124.34 | 105 | 125.40 |
| 6 | 122.89 | 56 | 124.36 | 106 | 125.42 |
| 7 | 122.93 | 57 | 124.37 | 107 | 125.48 |
| 8 | 122.99 | 58 | 124.37 | 108 | 125.49 |
| 9 | 123.04 | 59 | 124.39 | 109 | 125.50 |
| 10 | 123.08 | 60 | 124.39 | 110 | 125.52 |
| 11 | 123.09 | 61 | 124.41 | 111 | 125.54 |
| 12 | 123.10 | 62 | 124.44 | 112 | 125.56 |
| 13 | 123.31 | 63 | 124.53 | 113 | 125.61 |
| 14 | 123.34 | 64 | 124.53 | 114 | 125.67 |
| 15 | 123.39 | 65 | 124.54 | 115 | 125.72 |
| 16 | 123.40 | 66 | 124.55 | 116 | 125.76 |
| 17 | 123.41 | 67 | 124.55 | 117 | 125.77 |
| 18 | 123.41 | 68 | 124.55 | 118 | 125.78 |
| 19 | 123.46 | 69 | 124.55 | 119 | 125.79 |
| 20 | 123.49 | 70 | 124.58 | 120 | 125.84 |
| 21 | 123.51 | 71 | 124.67 | 121 | 125.87 |
| 22 | 123.57 | 72 | 124.69 | 122 | 125.87 |
| 23 | 123.58 | 73 | 124.73 | 123 | 125.90 |
| 24 | 123.59 | 74 | 124.77 | 124 | 125.90 |
| 25 | 123.60 | 75 | 124.78 | 125 | 125.93 |
| 26 | 123.66 | 76 | 124.78 | 126 | 125.93 |
| 27 | 123.67 | 77 | 124.80 | 127 | 125.93 |
| 28 | 123.72 | 78 | 124.80 | 128 | 125.94 |
| 29 | 123.75 | 79 | 124.81 | 129 | 125.98 |
| 30 | 123.77 | 80 | 124.85 | 130 | 126.00 |
| 31 | 123.78 | 81 | 124.91 | 131 | 126.03 |
| 32 | 123.84 | 82 | 124.92 | 132 | 126.05 |
| 33 | 123.91 | 83 | 124.92 | 133 | 126.05 |
| 34 | 123.93 | 84 | 124.96 | 134 | 126.06 |
| 35 | 123.95 | 85 | 125.00 | 135 | 126.09 |
| 36 | 123.95 | 86 | 125.01 | 136 | 126.15 |
| 37 | 123.98 | 87 | 125.02 | 137 | 126.15 |
| 38 | 123.99 | 88 | 125.02 | 138 | 126.16 |
| 39 | 124.05 | 89 | 125.03 | 139 | 126.19 |
| 40 | 124.05 | 90 | 125.04 | 140 | 126.19 |
| 41 | 124.06 | 91 | 125.05 | 141 | 126.25 |
| 42 | 124.12 | 92 | 125.07 | 142 | 126.26 |
| 43 | 124.14 | 93 | 125.08 | 143 | 126.33 |
| 44 | 124.15 | 94 | 125.09 | 144 | 126.35 |
| 45 | 124.16 | 95 | 125.14 | 145 | 126.45 |
| 46 | 124.19 | 96 | 125.18 | 146 | 126.50 |
| 47 | 124.23 | 97 | 125.21 | 147 | 126.57 |
| 48 | 124.27 | 98 | 125.21 | 148 | 126.62 |
| 49 | 124.28 | 99 | 125.22 | 149 | 126.64 |
| 50 | 124.28 | 100 | 125.25 | 150 | 126.95 |

**GO ON TO THE NEXT PAGE.**



Copyright © 2005 by College Board. All rights reserved.
Visit apcentral.collegeboard.com (for AP professionals) and www.collegeboard.com/apstudents (for students and parents).

(d) Use the simulation results to estimate the probability that was requested in part (c) and compare this estimate with the theoretical value you calculated.

After sample 84, minimum $\geq 125$.
Hence number of samples with minimum value of at least 125 is $n - 84 = 150 - 84 = 66$.

$$P(\text{minimum is 12 containers at least } 125) = \frac{\text{frequency of samples with min} \geq 125}{\text{Total number of samples}}$$

$$= \frac{66}{150} = .44$$

This probability is close to the theoretical value I calculated in part (b) of .435.
This is reasonable, since the sample size (150) is fairly large. By the law of large numbers, as the sample size increases, the observed ~~probability~~ proportion approaches the expected probability (theoretical estimate).

**END OF EXAMINATION**

---

**THE FOLLOWING INSTRUCTIONS APPLY TO THE BACK COVER OF THE SECTION II BOOKLET.**

- **MAKE SURE YOU HAVE COMPLETED THE IDENTIFICATION INFORMATION AS REQUESTED ON THE BACK OF THE SECTION II BOOKLET.**
- **CHECK TO SEE THAT YOUR AP NUMBER APPEARS IN THE BOX(ES) ON THE BACK COVER.**
- **MAKE SURE YOU HAVE USED THE SAME SET OF AP NUMBER LABELS ON ALL AP EXAMINATIONS YOU HAVE TAKEN THIS YEAR.**

**GO ON TO THE NEXT PAGE.**



Copyright © 2005 by College Board. All rights reserved.
Visit apcentral.collegeboard.com (for AP professionals) and www.collegeboard.com/apstudents (for students and parents).

6B

**Part B**

**Question 6**

**Spend about 25 minutes on this part of the exam.**

**Percent of Section II grade—25**

**Directions:** Show all your work. Indicate clearly the methods you use, because you will be graded on the correctness of your methods as well as on the accuracy of your results and explanation.

6. Regulations require that product labels on containers of food that are available for sale to the public accurately state the amount of food in those containers. Specifically, if milk containers are labeled to have 128 fluid ounces and the mean number of fluid ounces of milk in the containers is at least 128, the milk processor is considered to be in compliance with the regulations. The filling machines can be set to the labeled amount. Variability in the filling process causes the actual contents of milk containers to be normally distributed. A random sample of 12 containers of milk was drawn from the milk processing line in a plant, and the amount of milk in each container was recorded.

(a) The sample mean and standard deviation of this sample of 12 containers of milk were 127.2 ounces and 2.1 ounces, respectively. Is there sufficient evidence to conclude that the packaging plant is not in compliance with the regulations? Provide statistical justification for your answer.

One sample t-test Data is SRS ✓ Containers are independent ✓

10(12) < population ✓

$H_0: \mu = 128$ $H_a: \mu \neq 128$

$$t = \frac{\bar{x} - \mu}{\frac{s}{\sqrt{n}}} = \frac{127.2 - 128}{\frac{2.1}{\sqrt{12}}} = \frac{-.8}{.6062} = \underline{-1.3197}$$

$t = -1.3197$ $p = .0935$ $df = 11$

We must keep $H_0$. There is not sufficient evidence to conclude that the plant is not within regulations. This is due to the p-value of .0935 not being significant at the $\alpha = .05$ level.

GO ON TO THE NEXT PAGE.



Copyright © 2005 by College Board. All rights reserved.
Visit apcentral.collegeboard.com (for AP professionals) and www.collegeboard.com/apstudents (for students and parents).

6B

Inspectors decide to study a particular filling machine within this plant further. For this machine, the amount of milk in the containers has a mean of 128.0 fluid ounces and a standard deviation of 2.0 fluid ounces.

(b) What is the probability that a randomly selected container filled by this machine contains at least 125 fluid ounces?

$P(x>125) = P\left(\frac{x-\mu}{\sigma} > \frac{125-128}{2}\right) = P(z > -1.5) = .9332$

$P(x>125) = .9332$

(c) An inspector will randomly select 12 containers filled by this machine and record the amount of milk in each. What is the probability that the minimum (smallest amount of milk) recorded in the 12 containers will be at least 125 fluid ounces? (Note: In order for the minimum to be at least 125 fluid ounces, each of the 12 containers must contain at least 125 fluid ounces.)

$P(\text{All 12 over 125}) = P(x > 125)^{12} = (.9332)^{12} = \boxed{.43621}$

An analyst wants to use simulation to investigate the sampling distribution of the minimum. This analyst randomly generates 150 samples, each consisting of 12 observations, from a normal distribution with mean 128 and standard deviation 2 and finds the minimum for each sample. The 150 minimums (sorted from smallest to largest) are shown on the next page.

**GO ON TO THE NEXT PAGE.**



Copyright © 2005 by College Board. All rights reserved.
Visit apcentral.collegeboard.com (for AP professionals) and www.collegeboard.com/apstudents (for students and parents).

6B

| Sample | Minimum | Sample | Minimum | Sample | Minimum |
|---|---|---|---|---|---|
| 1 | 121.45 | 51 | 124.28 | 101 | 125.25 |
| 2 | 122.51 | 52 | 124.29 | 102 | 125.31 |
| 3 | 122.53 | 53 | 124.30 | 103 | 125.36 |
| 4 | 122.72 | 54 | 124.31 | 104 | 125.38 |
| 5 | 122.75 | 55 | 124.34 | 105 | 125.40 |
| 6 | 122.89 | 56 | 124.36 | 106 | 125.42 |
| 7 | 122.93 | 57 | 124.37 | 107 | 125.48 |
| 8 | 122.99 | 58 | 124.37 | 108 | 125.49 |
| 9 | 123.04 | 59 | 124.39 | 109 | 125.50 |
| 10 | 123.08 | 60 | 124.39 | 110 | 125.52 |
| 11 | 123.09 | 61 | 124.41 | 111 | 125.54 |
| 12 | 123.10 | 62 | 124.44 | 112 | 125.56 |
| 13 | 123.31 | 63 | 124.53 | 113 | 125.61 |
| 14 | 123.34 | 64 | 124.53 | 114 | 125.67 |
| 15 | 123.39 | 65 | 124.54 | 115 | 125.72 |
| 16 | 123.40 | 66 | 124.55 | 116 | 125.76 |
| 17 | 123.41 | 67 | 124.55 | 117 | 125.77 |
| 18 | 123.41 | 68 | 124.55 | 118 | 125.78 |
| 19 | 123.46 | 69 | 124.55 | 119 | 125.79 |
| 20 | 123.49 | 70 | 124.58 | 120 | 125.84 |
| 21 | 123.51 | 71 | 124.67 | 121 | 125.87 |
| 22 | 123.57 | 72 | 124.69 | 122 | 125.87 |
| 23 | 123.58 | 73 | 124.73 | 123 | 125.90 |
| 24 | 123.59 | 74 | 124.77 | 124 | 125.90 |
| 25 | 123.60 | 75 | 124.78 | 125 | 125.93 |
| 26 | 123.66 | 76 | 124.78 | 126 | 125.93 |
| 27 | 123.67 | 77 | 124.80 | 127 | 125.93 |
| 28 | 123.72 | 78 | 124.80 | 128 | 125.94 |
| 29 | 123.75 | 79 | 124.81 | 129 | 125.98 |
| 30 | 123.77 | 80 | 124.85 | 130 | 126.00 |
| 31 | 123.78 | 81 | 124.91 | 131 | 126.03 |
| 32 | 123.84 | 82 | 124.92 | 132 | 126.05 |
| 33 | 123.91 | 83 | 124.92 | 133 | 126.05 |
| 34 | 123.93 | 84 | 124.96 | 134 | 126.06 |
| 35 | 123.95 | 85 | 125.00 | 135 | 126.09 |
| 36 | 123.95 | 86 | 125.01 | 136 | 126.15 |
| 37 | 123.98 | 87 | 125.02 | 137 | 126.15 |
| 38 | 123.99 | 88 | 125.02 | 138 | 126.16 |
| 39 | 124.05 | 89 | 125.03 | 139 | 126.19 |
| 40 | 124.05 | 90 | 125.04 | 140 | 126.19 |
| 41 | 124.06 | 91 | 125.05 | 141 | 126.25 |
| 42 | 124.12 | 92 | 125.07 | 142 | 126.26 |
| 43 | 124.14 | 93 | 125.08 | 143 | 126.33 |
| 44 | 124.15 | 94 | 125.09 | 144 | 126.35 |
| 45 | 124.16 | 95 | 125.14 | 145 | 126.45 |
| 46 | 124.19 | 96 | 125.18 | 146 | 126.50 |
| 47 | 124.23 | 97 | 125.21 | 147 | 126.57 |
| 48 | 124.27 | 98 | 125.21 | 148 | 126.62 |
| 49 | 124.28 | 99 | 125.22 | 149 | 126.64 |
| 50 | 124.28 | 100 | 125.25 | 150 | 126.95 |

**GO ON TO THE NEXT PAGE.**



Copyright © 2005 by College Board. All rights reserved.
Visit apcentral.collegeboard.com (for AP professionals) and www.collegeboard.com/apstudents (for students and parents).

(d) Use the simulation results to estimate the probability that was requested in part (c) and compare this estimate with the theoretical value you calculated.

$$\frac{\#\text{ over } 125}{150} = \frac{66}{150} = .44$$

predicted value is .4362 while simulated value is .44
The simulated proportion is a little higher, but still well with sampling variability.

**END OF EXAMINATION**

---

**THE FOLLOWING INSTRUCTIONS APPLY TO THE BACK COVER OF THE SECTION II BOOKLET.**

- **MAKE SURE YOU HAVE COMPLETED THE IDENTIFICATION INFORMATION AS REQUESTED ON THE BACK OF THE SECTION II BOOKLET.**
- **CHECK TO SEE THAT YOUR AP NUMBER APPEARS IN THE BOX(ES) ON THE BACK COVER.**
- **MAKE SURE YOU HAVE USED THE SAME SET OF AP NUMBER LABELS ON ALL AP EXAMINATIONS YOU HAVE TAKEN THIS YEAR.**

**GO ON TO THE NEXT PAGE.**



Copyright © 2005 by College Board. All rights reserved.
Visit apcentral.collegeboard.com (for AP professionals) and www.collegeboard.com/apstudents (for students and parents).

6C

**Part B**

**Question 6**

**Spend about 25 minutes on this part of the exam.**

**Percent of Section II grade—25**

**Directions:** Show all your work. Indicate clearly the methods you use, because you will be graded on the correctness of your methods as well as on the accuracy of your results and explanation.

6. Regulations require that product labels on containers of food that are available for sale to the public accurately state the amount of food in those containers. Specifically, if milk containers are labeled to have 128 fluid ounces and the mean number of fluid ounces of milk in the containers is at least 128, the milk processor is considered to be in compliance with the regulations. The filling machines can be set to the labeled amount. Variability in the filling process causes the actual contents of milk containers to be normally distributed. A random sample of 12 containers of milk was drawn from the milk processing line in a plant, and the amount of milk in each container was recorded.

   (a) The sample mean and standard deviation of this sample of 12 containers of milk were 127.2 ounces and 2.1 ounces, respectively. Is there sufficient evidence to conclude that the packaging plant is not in compliance with the regulations? Provide statistical justification for your answer.

1 - Sampl. t test. ($\alpha = .05$)

- SRS
- Normally distribution
- $\sigma = 2.1$

$n = 12$.

$df = n - 1 = 11$

$H_0: \mu_{\bar{x}} = 128$

$H_a: \mu_{\bar{x}} < 128$.

$$t = \frac{127.2 - 128}{\frac{2.1}{\sqrt{12}}} = -.54$$

P-Value = tcdf(-1000, -.54, 11) = .30

Since the P-Value > .05, we fail to reject $H_0$.

GO ON TO THE NEXT PAGE.



Copyright © 2005 by College Board. All rights reserved.
Visit apcentral.collegeboard.com (for AP professionals) and www.collegeboard.com/apstudents (for students and parents).

6C

Inspectors decide to study a particular filling machine within this plant further. For this machine, the amount of milk in the containers has a mean of 128.0 fluid ounces and a standard deviation of 2.0 fluid ounces.

(b) What is the probability that a randomly selected container filled by this machine contains at least 125 fluid ounces?

$P(x \geq 125)$

$z = \frac{125 - 128}{2} = -1.5$

P-Value = normalcdf(-1000, -1.5) = .0668

(c) An inspector will randomly select 12 containers filled by this machine and record the amount of milk in each. What is the probability that the minimum (smallest amount of milk) recorded in the 12 containers will be at least 125 fluid ounces? (Note: In order for the minimum to be at least 125 fluid ounces, each of the 12 containers must contain at least 125 fluid ounces.)

$P(\bar{x} \geq 125)$

$z = \frac{125 - 128}{\sqrt{\frac{.067(1-.067)}{12}}} = \frac{-3}{.07} = -42.86$

P-Value = normalcdf(-1000, -42.86) = 0

Since P-Value is 0, the probability that the minimum recorded in the 12 containers will not be at least 125 fluid ounces is 0.

An analyst wants to use simulation to investigate the sampling distribution of the minimum. This analyst randomly generates 150 samples, each consisting of 12 observations, from a normal distribution with mean 128 and standard deviation 2 and finds the minimum for each sample. The 150 minimums (sorted from smallest to largest) are shown on the next page.

**GO ON TO THE NEXT PAGE.**



Copyright © 2005 by College Board. All rights reserved.
Visit apcentral.collegeboard.com (for AP professionals) and www.collegeboard.com/apstudents (for students and parents).

6C

| Sample | Minimum | Sample | Minimum | Sample | Minimum |
|---|---|---|---|---|---|
| 1 | 121.45 | 51 | 124.28 | 101 | 125.25 |
| 2 | 122.51 | 52 | 124.29 | 102 | 125.31 |
| 3 | 122.53 | 53 | 124.30 | 103 | 125.36 |
| 4 | 122.72 | 54 | 124.31 | 104 | 125.38 |
| 5 | 122.75 | 55 | 124.34 | 105 | 125.40 |
| 6 | 122.89 | 56 | 124.36 | 106 | 125.42 |
| 7 | 122.93 | 57 | 124.37 | 107 | 125.48 |
| 8 | 122.99 | 58 | 124.37 | 108 | 125.49 |
| 9 | 123.04 | 59 | 124.39 | 109 | 125.50 |
| 10 | 123.08 | 60 | 124.39 | 110 | 125.52 |
| 11 | 123.09 | 61 | 124.41 | 111 | 125.54 |
| 12 | 123.10 | 62 | 124.44 | 112 | 125.56 |
| 13 | 123.31 | 63 | 124.53 | 113 | 125.61 |
| 14 | 123.34 | 64 | 124.53 | 114 | 125.67 |
| 15 | 123.39 | 65 | 124.54 | 115 | 125.72 |
| 16 | 123.40 | 66 | 124.55 | 116 | 125.76 |
| 17 | 123.41 | 67 | 124.55 | 117 | 125.77 |
| 18 | 123.41 | 68 | 124.55 | 118 | 125.78 |
| 19 | 123.46 | 69 | 124.55 | 119 | 125.79 |
| 20 | 123.49 | 70 | 124.58 | 120 | 125.84 |
| 21 | 123.51 | 71 | 124.67 | 121 | 125.87 |
| 22 | 123.57 | 72 | 124.69 | 122 | 125.87 |
| 23 | 123.58 | 73 | 124.73 | 123 | 125.90 |
| 24 | 123.59 | 74 | 124.77 | 124 | 125.90 |
| 25 | 123.60 | 75 | 124.78 | 125 | 125.93 |
| 26 | 123.66 | 76 | 124.78 | 126 | 125.93 |
| 27 | 123.67 | 77 | 124.80 | 127 | 125.93 |
| 28 | 123.72 | 78 | 124.80 | 128 | 125.94 |
| 29 | 123.75 | 79 | 124.81 | 129 | 125.98 |
| 30 | 123.77 | 80 | 124.85 | 130 | 126.00 |
| 31 | 123.78 | 81 | 124.91 | 131 | 126.03 |
| 32 | 123.84 | 82 | 124.92 | 132 | 126.05 |
| 33 | 123.91 | 83 | 124.92 | 133 | 126.05 |
| 34 | 123.93 | 84 | 124.96 | 134 | 126.06 |
| 35 | 123.95 | 85 | 125.00 | 135 | 126.09 |
| 36 | 123.95 | 86 | 125.01 | 136 | 126.15 |
| 37 | 123.98 | 87 | 125.02 | 137 | 126.15 |
| 38 | 123.99 | 88 | 125.02 | 138 | 126.16 |
| 39 | 124.05 | 89 | 125.03 | 139 | 126.19 |
| 40 | 124.05 | 90 | 125.04 | 140 | 126.19 |
| 41 | 124.06 | 91 | 125.05 | 141 | 126.25 |
| 42 | 124.12 | 92 | 125.07 | 142 | 126.26 |
| 43 | 124.14 | 93 | 125.08 | 143 | 126.33 |
| 44 | 124.15 | 94 | 125.09 | 144 | 126.35 |
| 45 | 124.16 | 95 | 125.14 | 145 | 126.45 |
| 46 | 124.19 | 96 | 125.18 | 146 | 126.50 |
| 47 | 124.23 | 97 | 125.21 | 147 | 126.57 |
| 48 | 124.27 | 98 | 125.21 | 148 | 126.62 |
| 49 | 124.28 | 99 | 125.22 | 149 | 126.64 |
| 50 | 124.28 | 100 | 125.25 | 150 | 126.95 |

**GO ON TO THE NEXT PAGE.**



Copyright © 2005 by College Board. All rights reserved.
Visit apcentral.collegeboard.com (for AP professionals) and www.collegeboard.com/apstudents (for students and parents).

6C

(d) Use the simulation results to estimate the probability that was requested in part (c) and compare this estimate with the theoretical value you calculated.

$\frac{84}{140} = \hat{p} = .56$

Prob. from Simulation = .56

theoretical Value = 0.

56% difference in comparing the theoretical results and the results from the simulation.

**END OF EXAMINATION**

---

**THE FOLLOWING INSTRUCTIONS APPLY TO THE BACK COVER OF THE SECTION II BOOKLET.**

- **MAKE SURE YOU HAVE COMPLETED THE IDENTIFICATION INFORMATION AS REQUESTED ON THE BACK OF THE SECTION II BOOKLET.**
- **CHECK TO SEE THAT YOUR AP NUMBER APPEARS IN THE BOX(ES) ON THE BACK COVER.**
- **MAKE SURE YOU HAVE USED THE SAME SET OF AP NUMBER LABELS ON ALL AP EXAMINATIONS YOU HAVE TAKEN THIS YEAR.**

**GO ON TO THE NEXT PAGE.**



Copyright © 2005 by College Board. All rights reserved.
Visit apcentral.collegeboard.com (for AP professionals) and www.collegeboard.com/apstudents (for students and parents).